Developed with funds provided by the National Science Foundation

Some items on this assessment were drawn from existing databases of items, such as released items from the TIMSS.

Name _____ Date _____

For each question, circle or write in the best answer.

1. For a good investigation about sound, which pair of strings would you compare?

a) 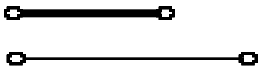

b) 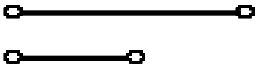

c) 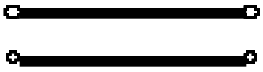

2.

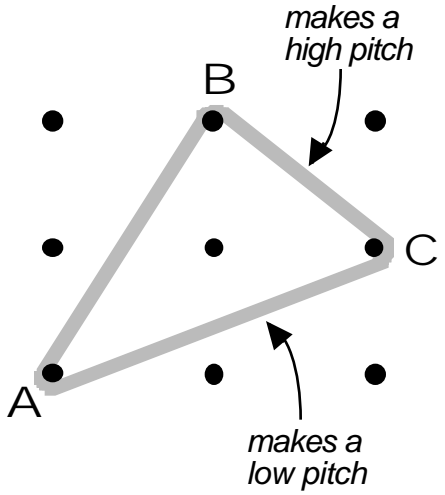

From the data shown, where is the rubberband stretched the most?

a) between A and B

b) between A and C

c) between B and C

3.

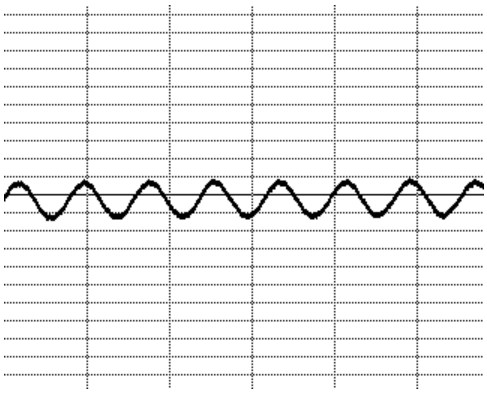

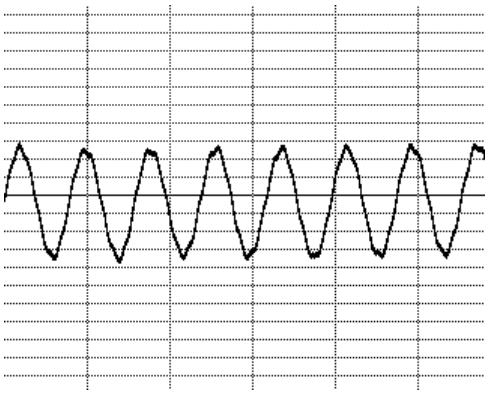

According to these data, how are these sounds different?

a) in pitch

b) in volume

c) both pitch and volume

4.

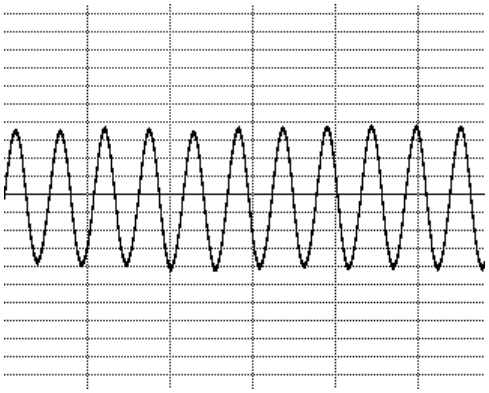

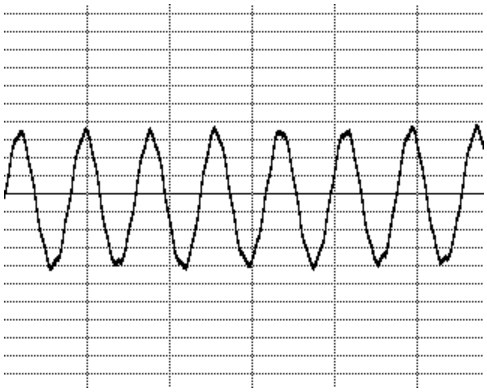

According to these data, how are these sounds different?

a) in pitch

b) in volume

c) both pitch and volume